Pracovní list – PLODY A SEMENA V LESE

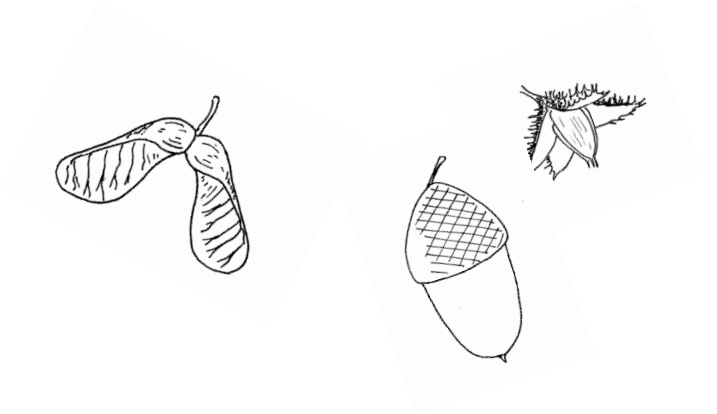

muzeum ŘÍČANY

Datum:

BADATELÉ:

1. OTÁZKA

---

2. MYSLÍME SI, ŽE

	VÍTR	SRST	POTRAVA	?
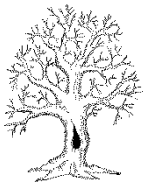	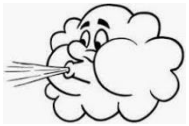	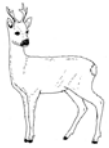	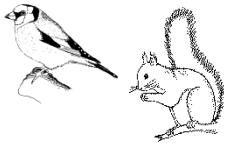	?
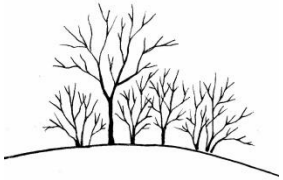	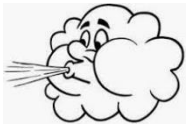	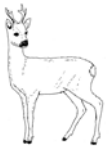	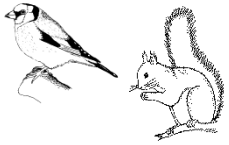	?
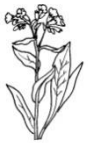	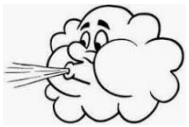	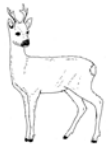	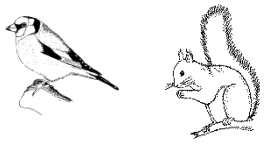	?

3. JAK NA TO:

4.UDĚLEJ ČÁRKU ZA KAŽDÝ DRUH:

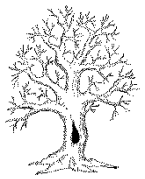	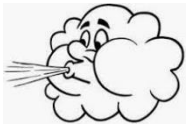	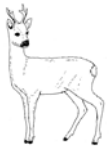	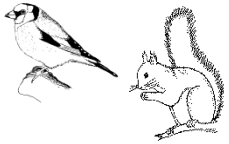	?

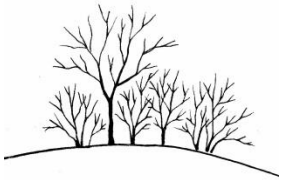	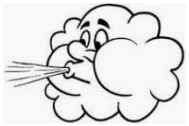	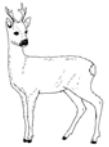	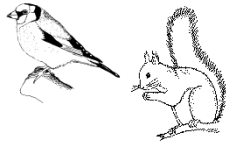	?

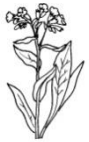	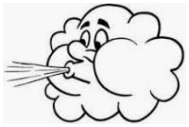	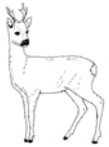	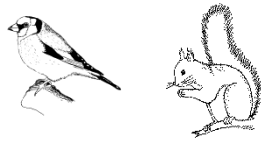	?

5. JAK TO DOPADLO?